Counting Candy Hearts (B)

Name: _____ Date: _____

Count how many candy hearts there are in each group.

1.

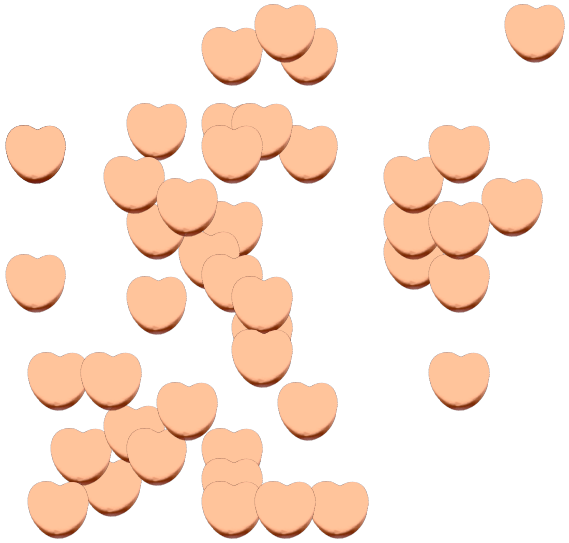

There are _____ orange hearts in the group below.

2.

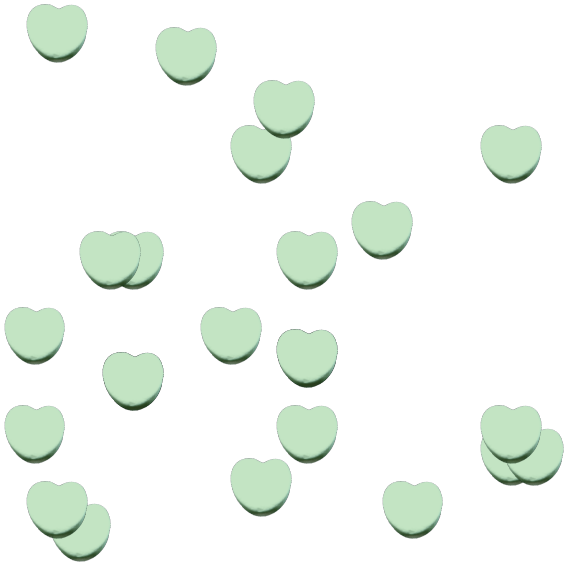

There are _____ green hearts in the group below.

3.

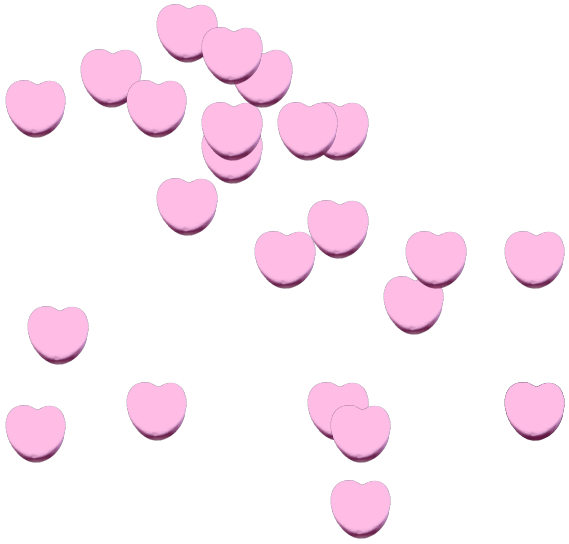

There are _____ pink hearts in the group below.

4.

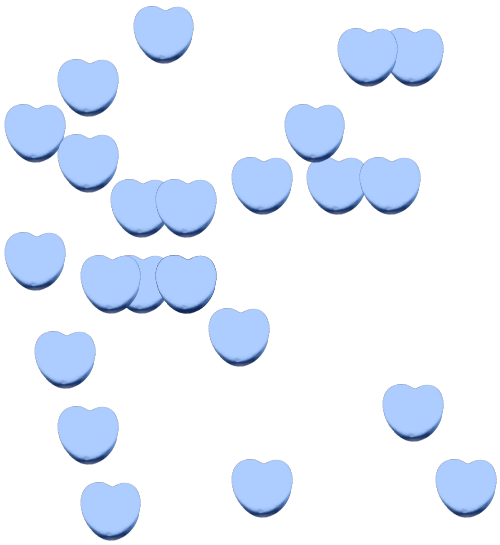

There are _____ blue hearts in the group below.

Counting Candy Hearts (B) Answers

Name: _____ Date: _____

Count how many candy hearts there are in each group.

1.

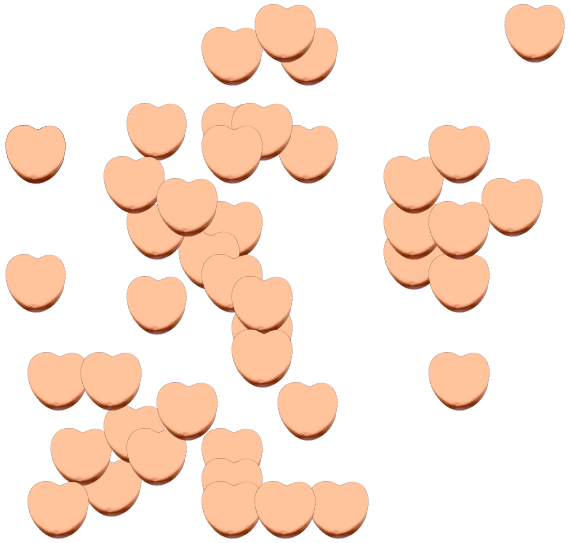

There are 43 orange hearts in the group below.

2.

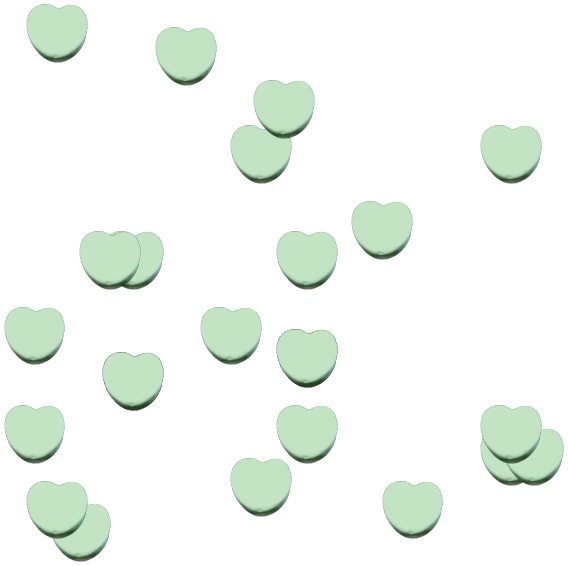

There are 22 green hearts in the group below.

3.

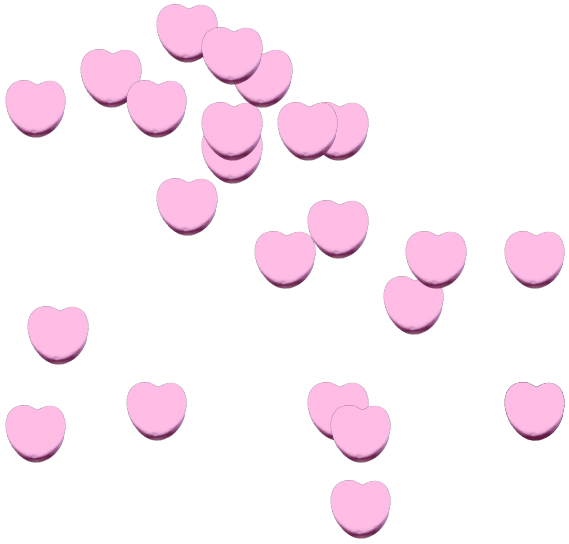

There are 23 pink hearts in the group below.

4.

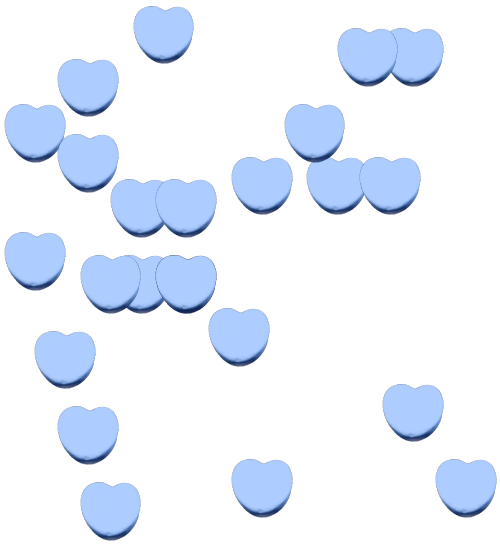

There are 23 blue hearts in the group below.