Algebra Rectangles (A)

Name: _____ Date: _____ Score: _____

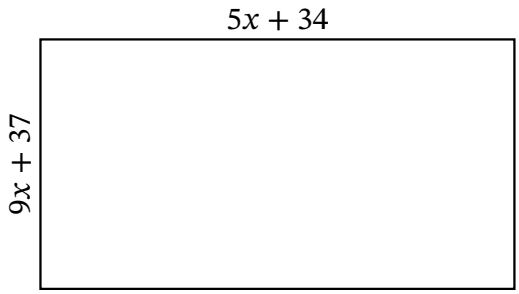

Determine the Value of x, Length, Width and Area for each rectangle.

Perimeter: µm
Value of x: µm
Length: µm
Width: µm
Area: μm^2

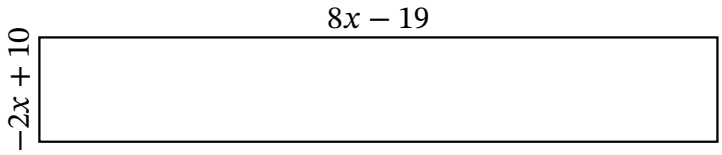

Perimeter: m
Value of x: m
Length: m
Width: m
Area: m^2

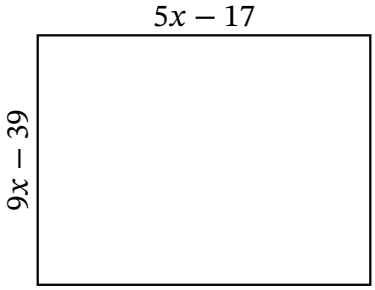

Perimeter: nm
Value of x: nm
Length: nm
Width: nm
Area: nm^2

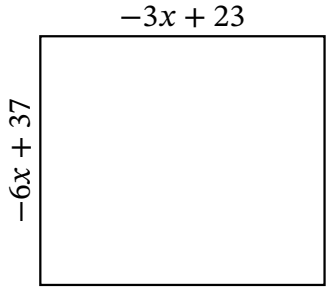

Perimeter: cm
Value of x: cm
Length: cm
Width: cm
Area: cm^2

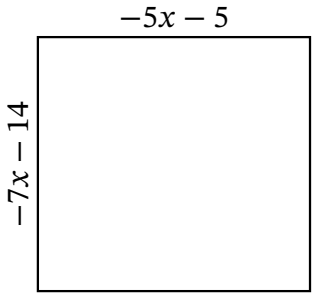

Perimeter: ft
Value of x: ft
Length: ft
Width: ft
Area: ft^2